KEMENTERIAN PELAJARAN MALAYSIA

NKRA - PENDIDIKAN

INSTRUMEN NUMERASI BERTULIS
SARINGAN 1 (SK)
TAHUN 2
2013

MAKLUMAT MURID

NAMA : .....

KELAS : .....

JANTINA : LELAKI ( ) PEREMPUAN ( )

April

1. Instrumen ini adalah dalam dwibahasa.
2. Item dalam Bahasa Inggeris mendahului item yang sepadan dalam Bahasa Melayu.
3. Instrumen ini mengandungi 20 item.
4. Guru **perlu** membantu murid memahami tugasan item.

LINUS © *Hak Cipta Kerajaan Malaysia 2013*

1.

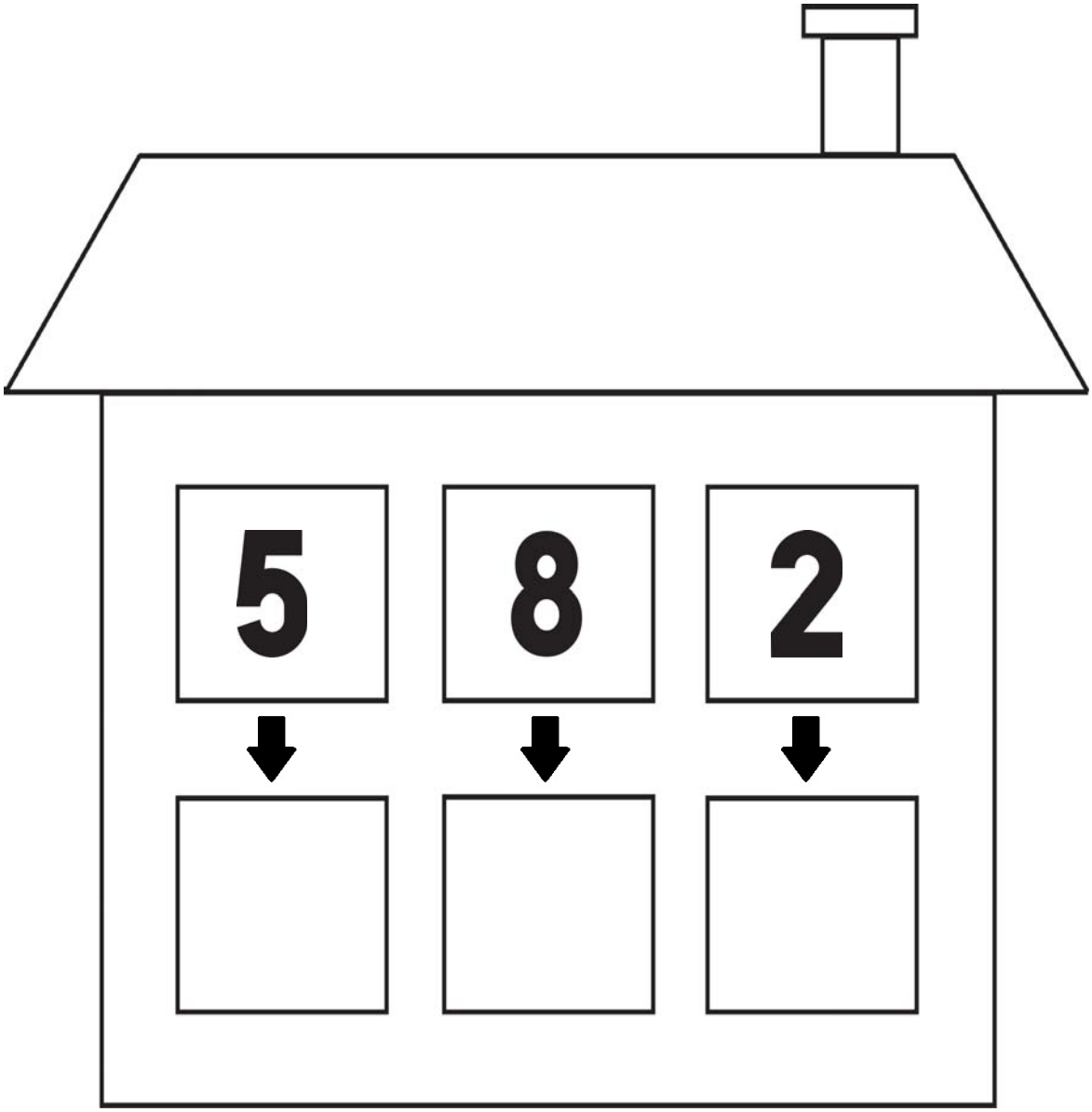

Rewrite the numerals in the boxes.
   Tulis semula angka dalam petak.

LINUS © *Hak Cipta Kerajaan Malaysia 2013*

2.

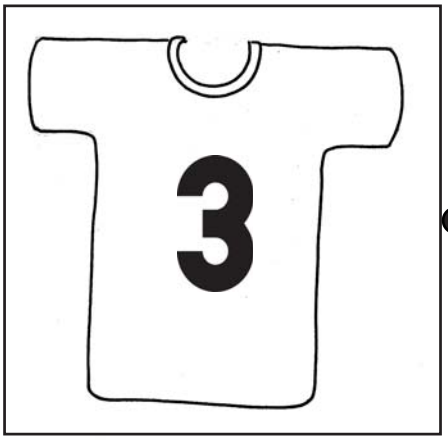

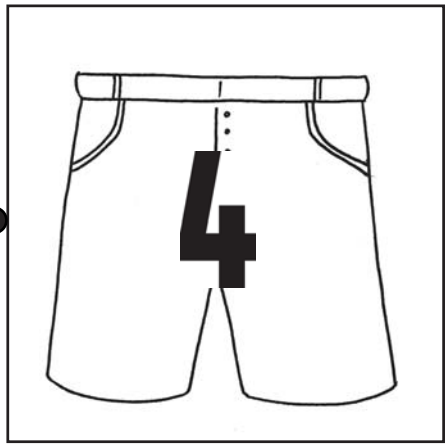

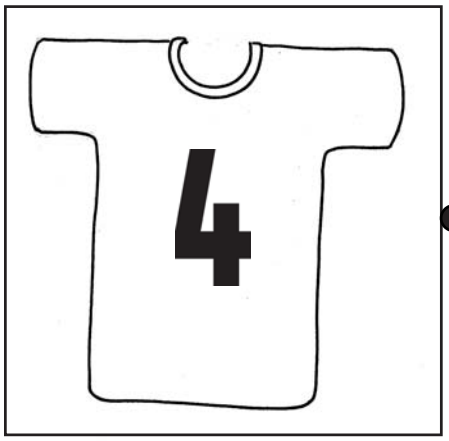

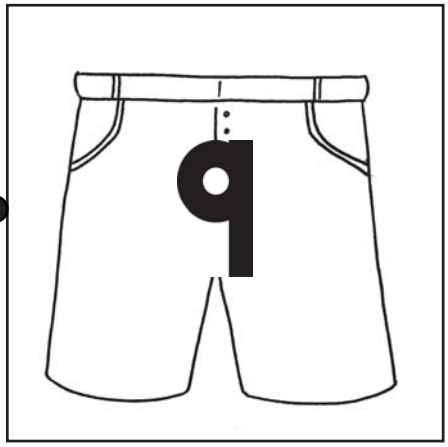

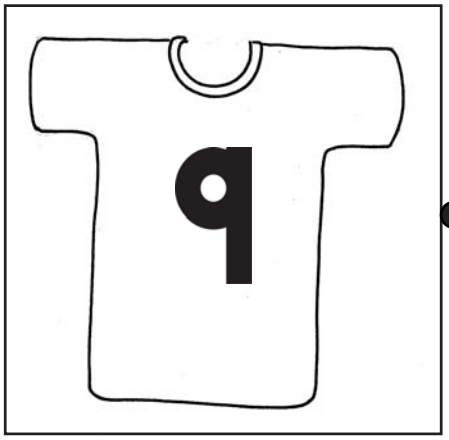

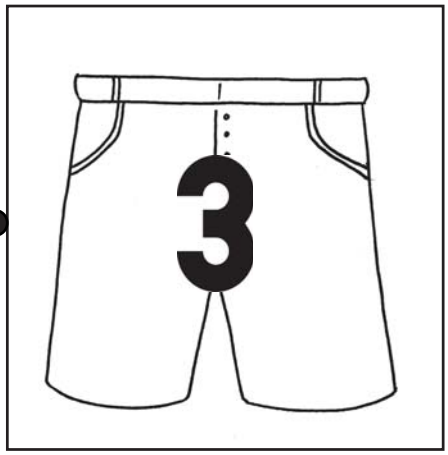

Match the same numerals.
   Padankan angka yang sama.

LINUS © *Hak Cipta Kerajaan Malaysia 2013*

3.

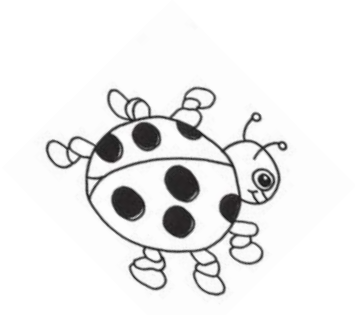

Count and write the missing numbers.
   Tulis nombor yang tertinggal.

21	22		24		26

LINUS © *Hak Cipta Kerajaan Malaysia 2013*

4.

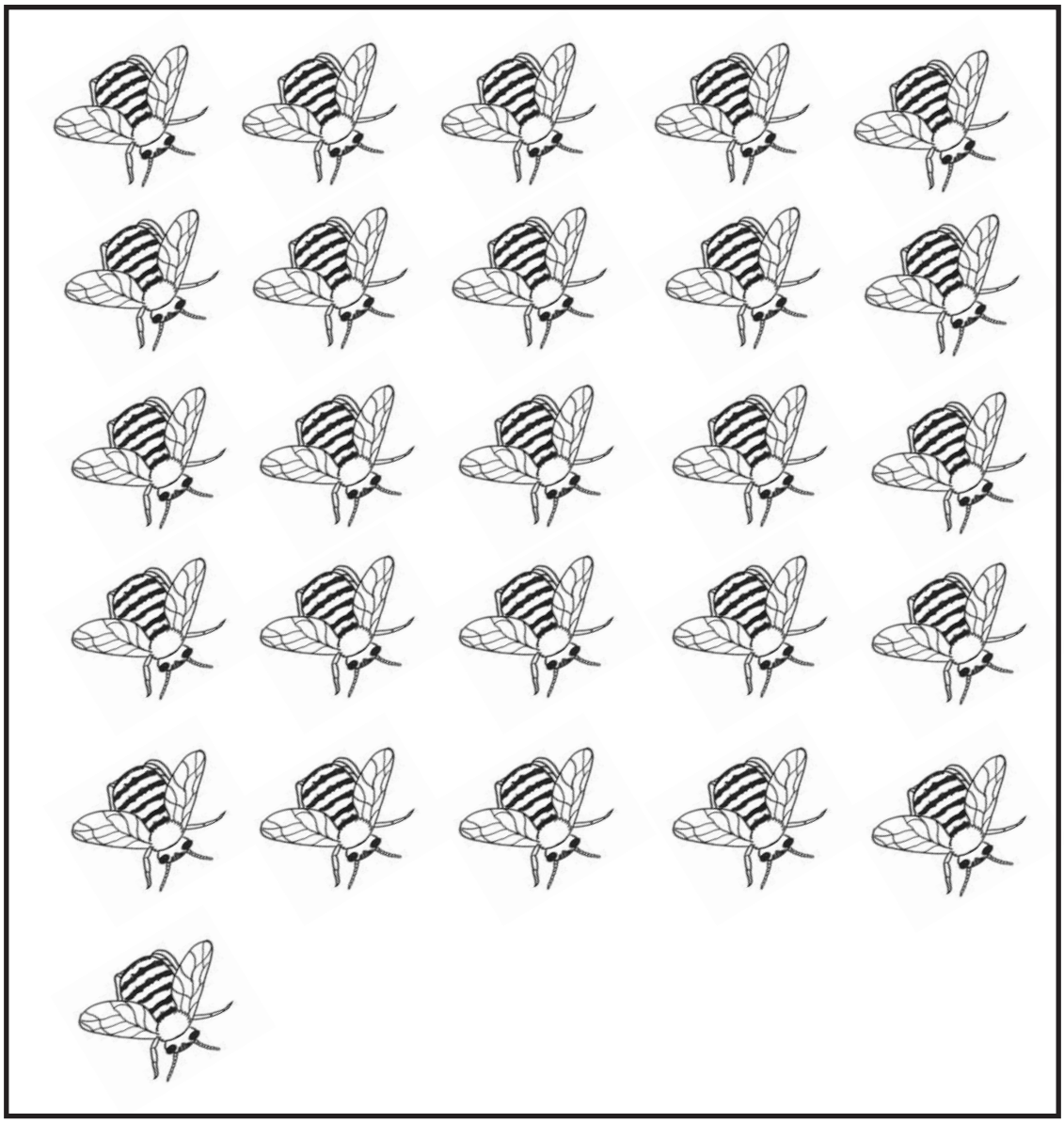

Count the bees and write the number.
   Bilang dan tulis jumlah lebah.

LINUS © *Hak Cipta Kerajaan Malaysia 2013*

5.

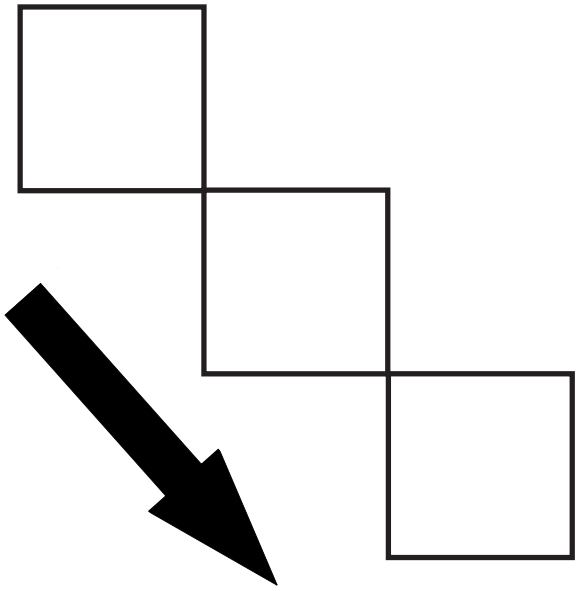

Write the numbers in descending order.
   Tulis nombor mengikut tertib menurun.

30	40	20

LINUS © *Hak Cipta Kerajaan Malaysia 2013*

6.

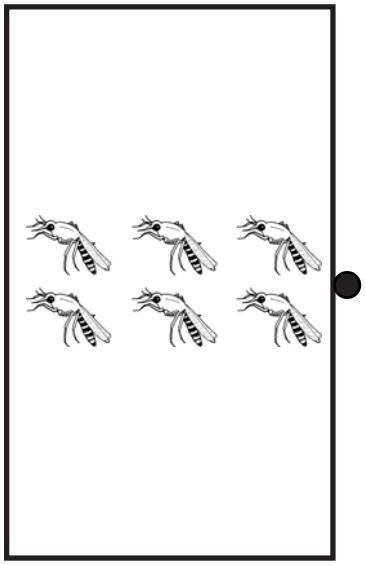

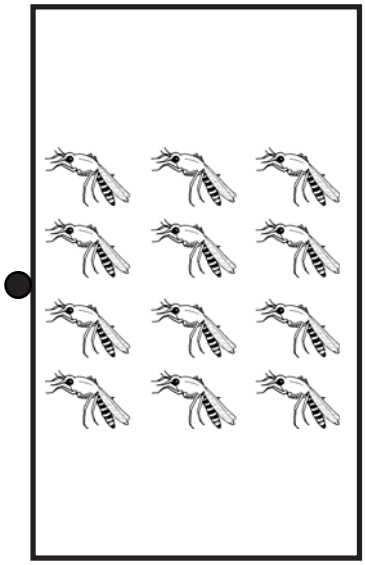

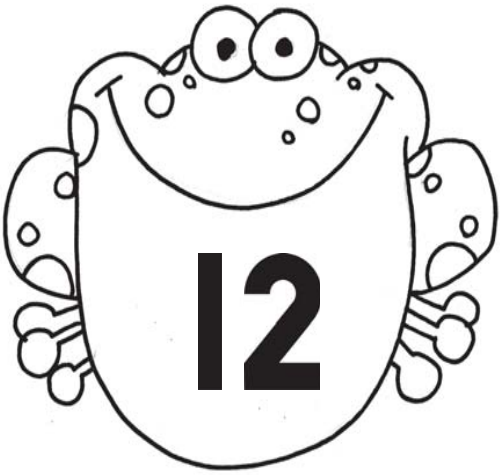

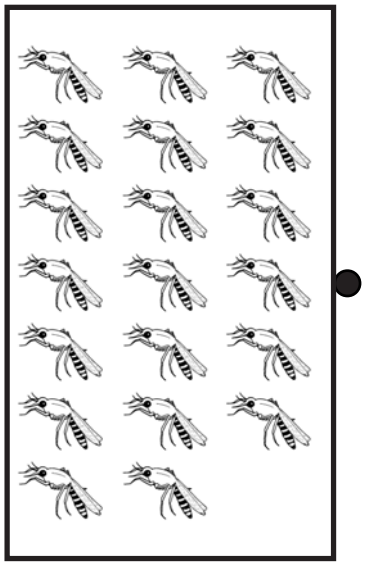

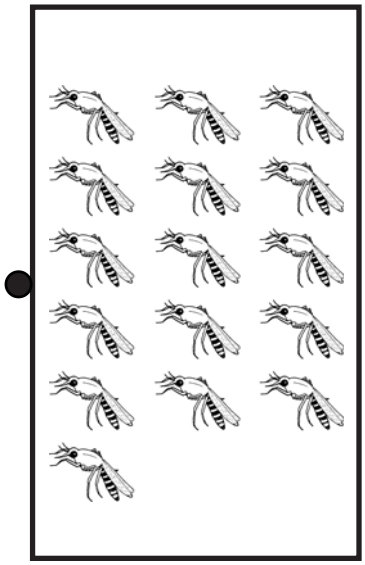

Match the number given with the correct number of mosquitoes.

   Padankan nombor dengan bilangan nyamuk yang betul.

LINUS © *Hak Cipta Kerajaan Malaysia 2013*

7.

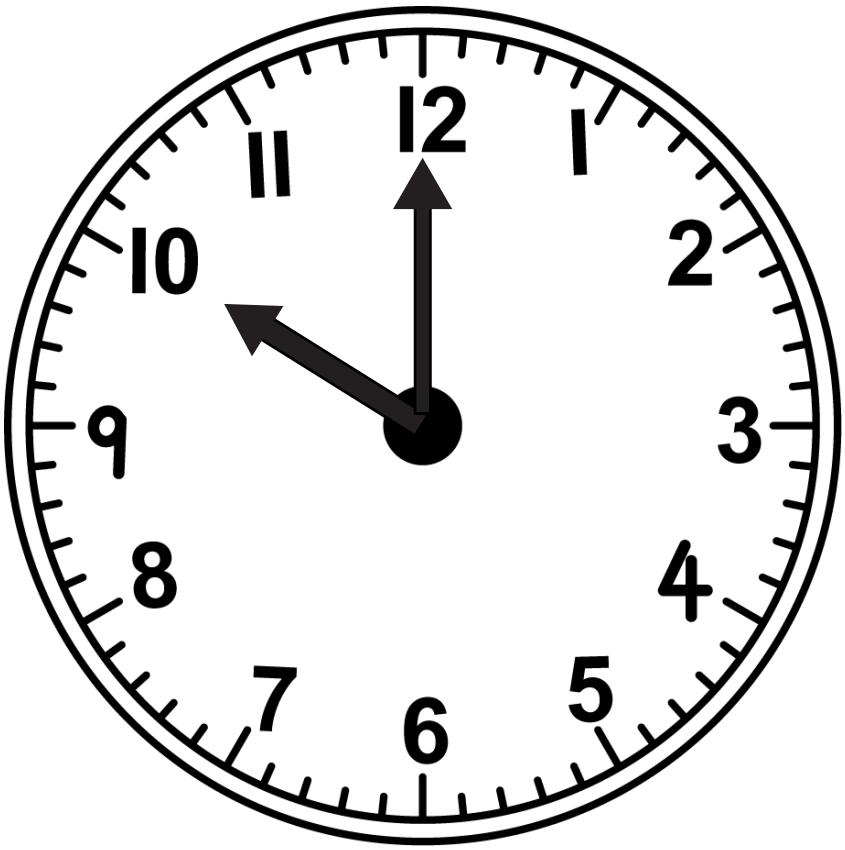

Write the correct time.
   Tulis masa yang betul.

pukul ☐ o'clock

LINUS © *Hak Cipta Kerajaan Malaysia 2013*

8. Tick (✓) the first month of the year.
   Tandakan (✓) bulan pertama dalam setahun.

December *Disember*	
June *Jun*	
January *Januari*	

LINUS © *Hak Cipta Kerajaan Malaysia 2013*

9.

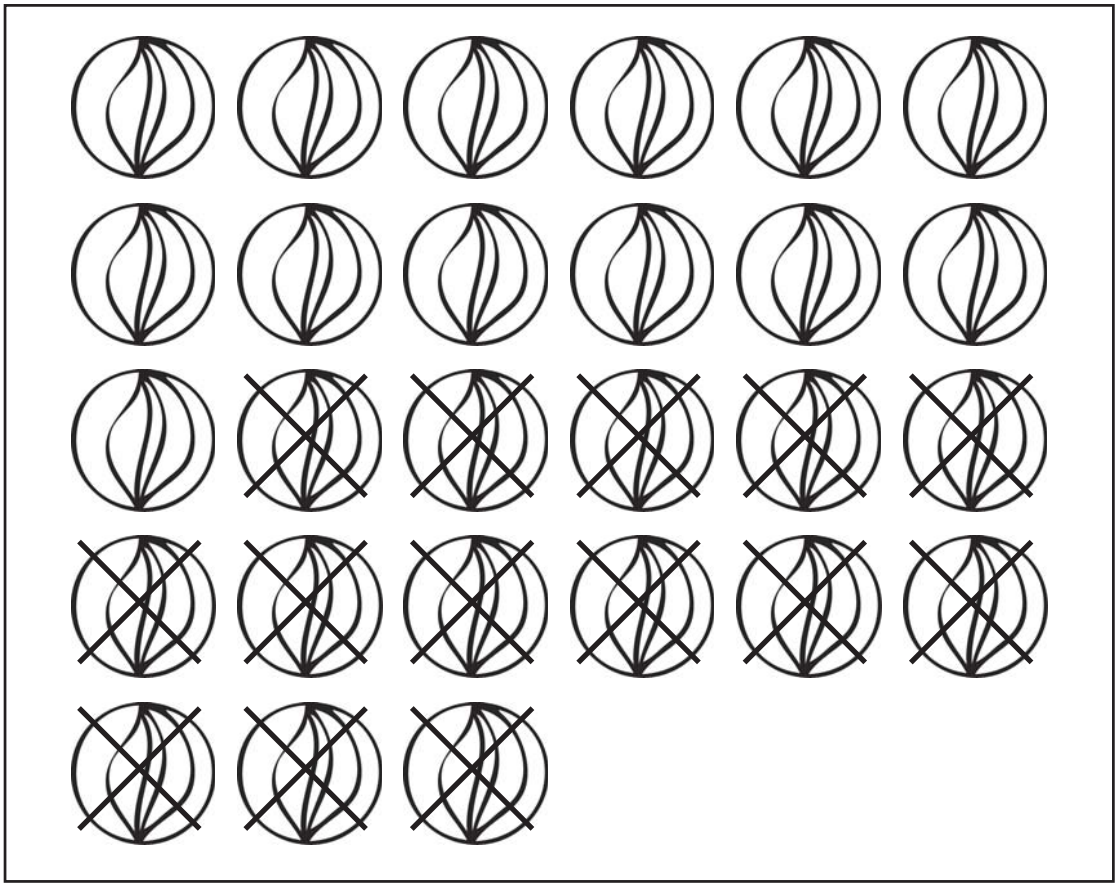

Write the correct answer.
   Tulis jawapan yang betul.

27 − 14 = ☐

LINUS © *Hak Cipta Kerajaan Malaysia 2013*

10. Add.

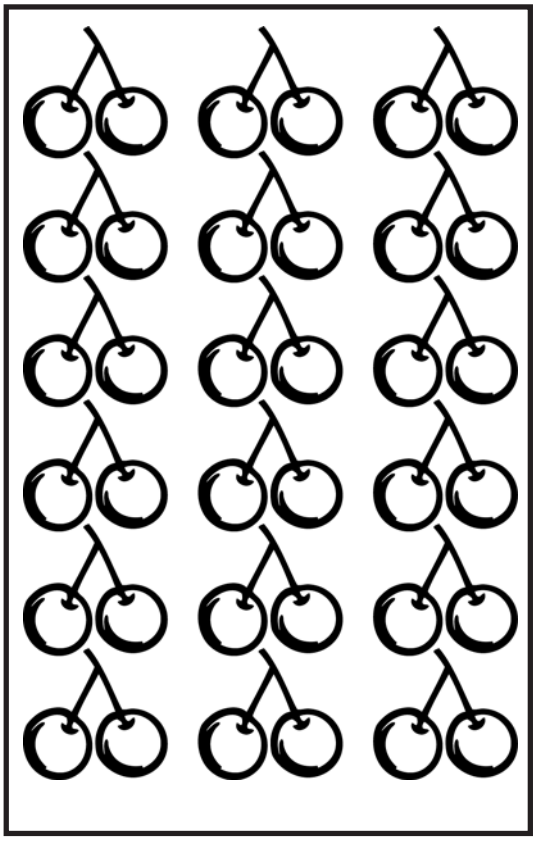

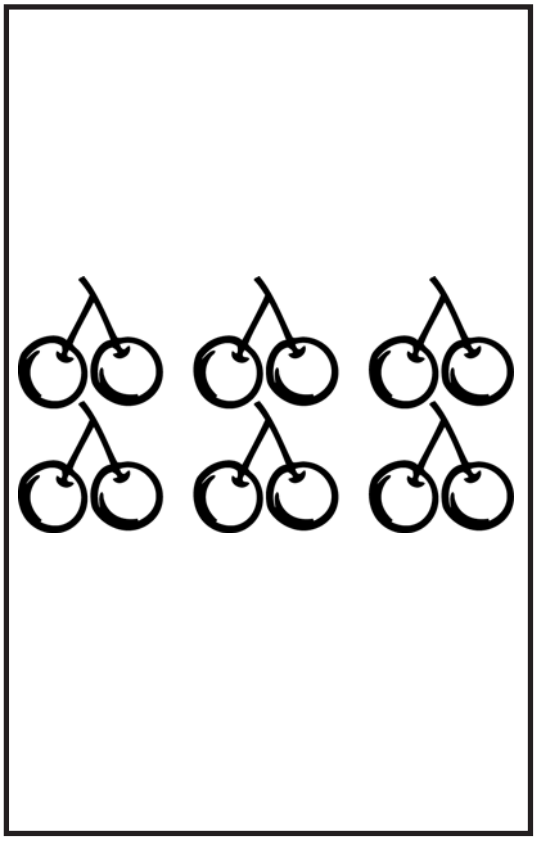

Tambah.

and
dan

$$\begin{array}{r} 36 \\ +\ 12 \\ \hline \\ \hline \end{array}$$

LINUS © *Hak Cipta Kerajaan Malaysia 2013*

11.

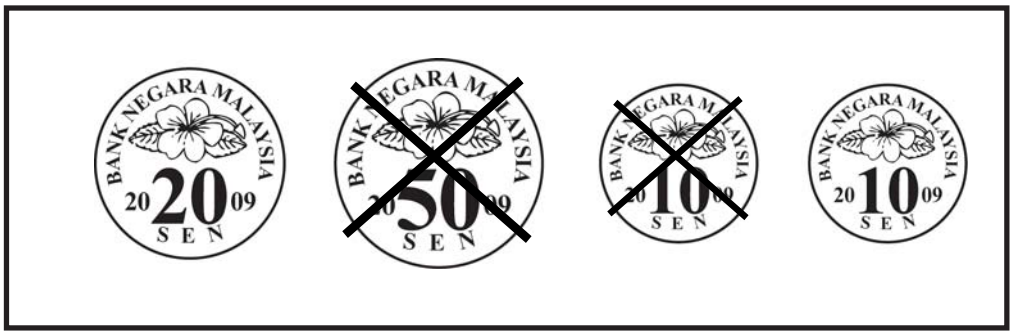

Circle the correct answer.
Bulatkan pada jawapan yang betul.

90 sen − 60 sen =

20 sen **30 sen**

LINUS © *Hak Cipta Kerajaan Malaysia 2013*

12.

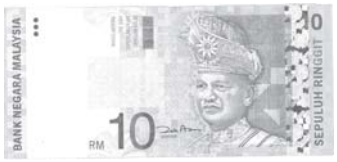

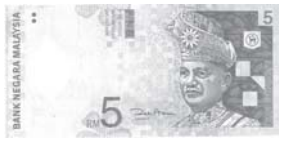

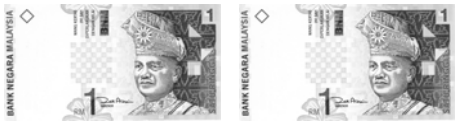

Write the answer in the box.
Tulis jawapan dalam petak.

and
dan

RM10 + RM ☐ = RM17

LINUS © *Hak Cipta Kerajaan Malaysia 2013*

13.

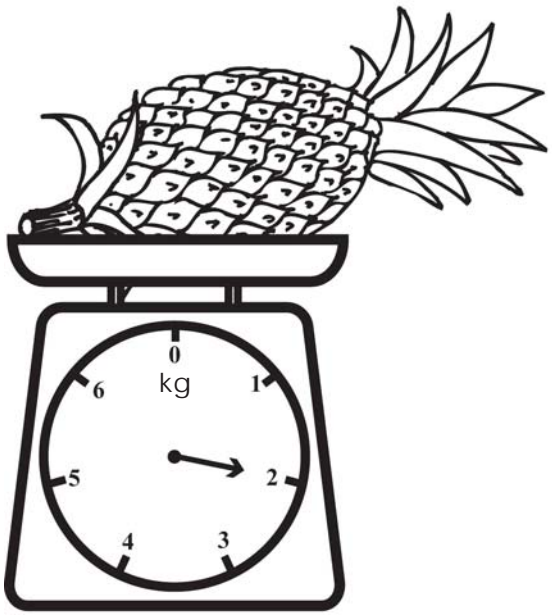

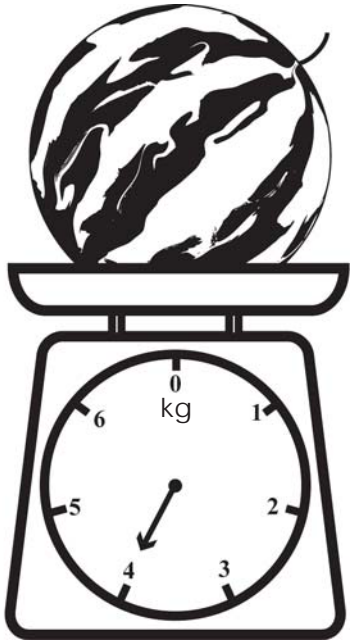

Tick (✓) the heavier object.
Tandakan (✓) pada objek yang lebih berat.

LINUS © *Hak Cipta Kerajaan Malaysia 2013*

14.

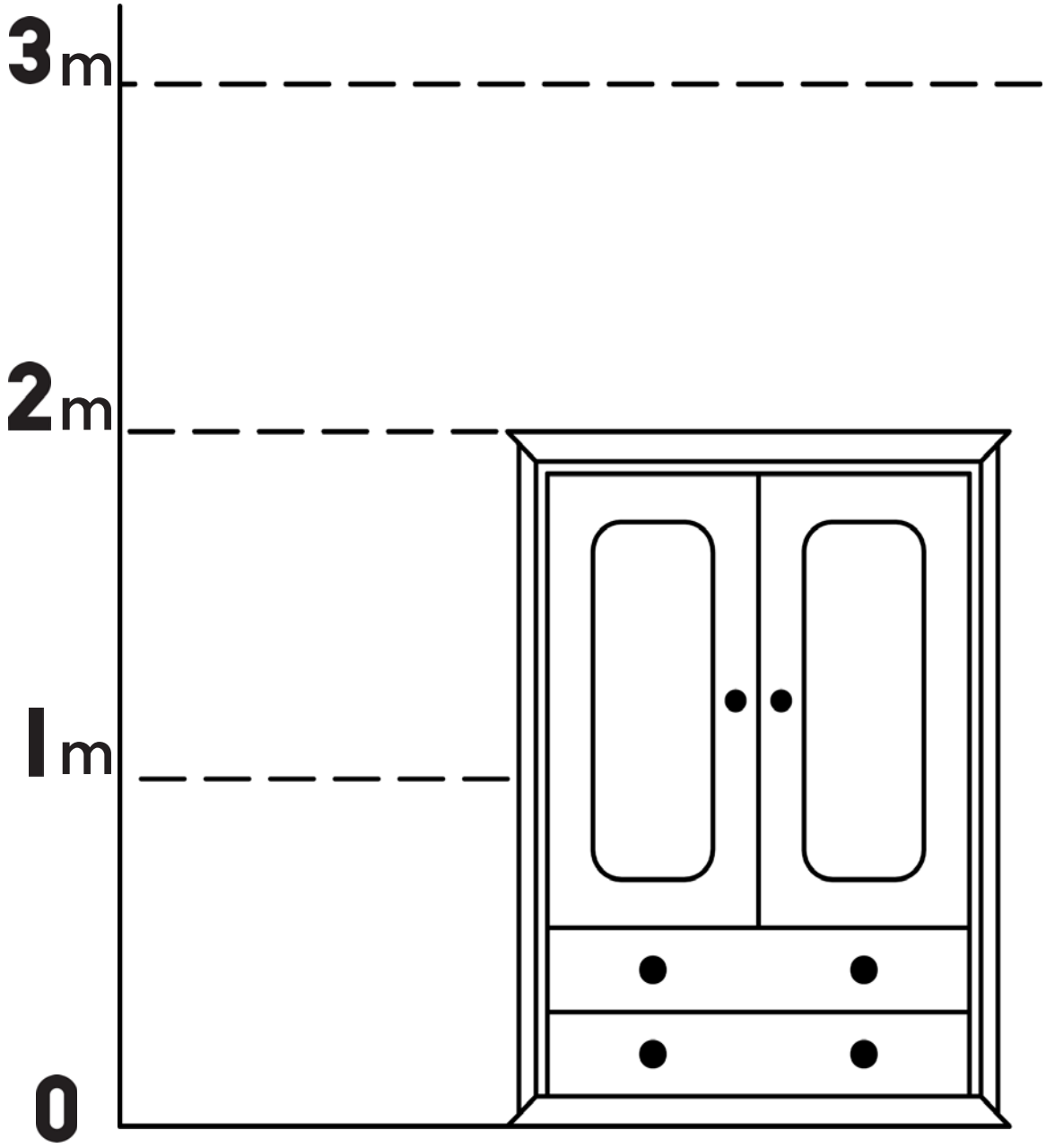

Circle the correct height of the cupboard.
Bulatkan ukuran tinggi almari yang betul.

2m	3m	1m

LINUS © *Hak Cipta Kerajaan Malaysia 2013*

15.

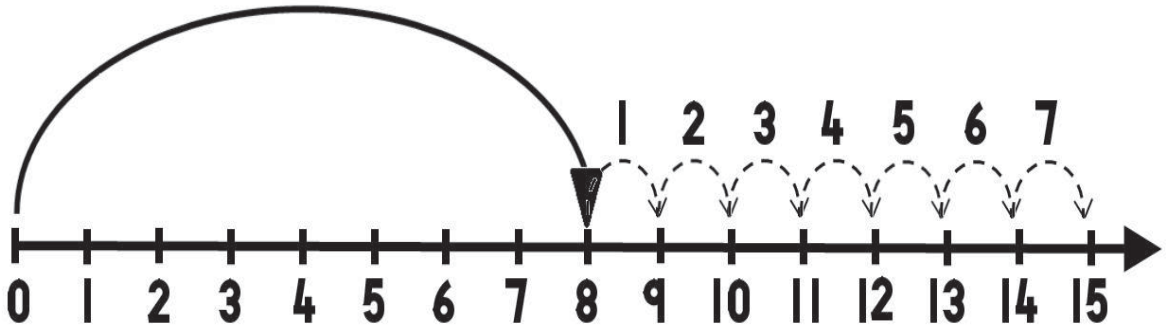

Write the symbol (+) or (–).
Tulis simbol (+) *atau* (–).

8 ☐ 7 = 15

LINUS © *Hak Cipta Kerajaan Malaysia 2013*

16.

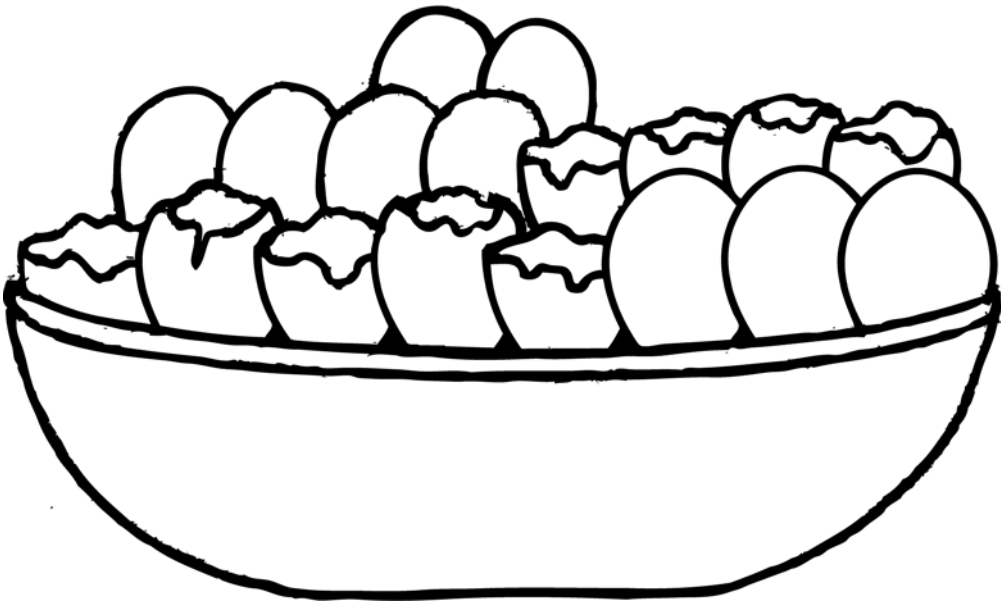

Tick (✓) the correct number sentence.
Tandakan (✓) pada ayat matematik yang betul.

18 − 9 = 9	
18 + 9 = 9	

LINUS © *Hak Cipta Kerajaan Malaysia 2013*

17.

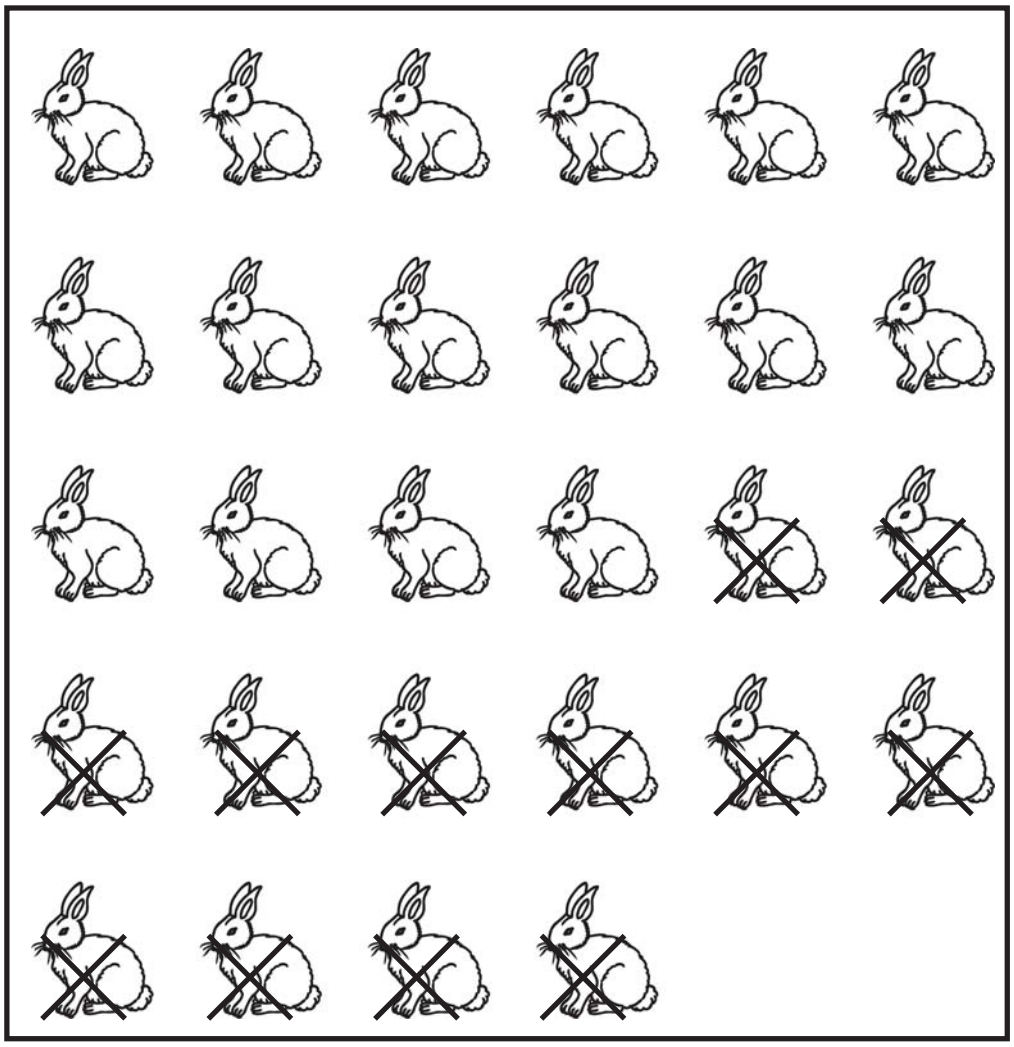

Anthony had 28 rabbits. He sold 12 rabbits.
How many rabbits left?
Anthony ada 28 *arnab. Dia telah menjual* 12 *arnab. Berapa ekor arnab yang tinggal*?

LINUS © *Hak Cipta Kerajaan Malaysia 2013*

18.

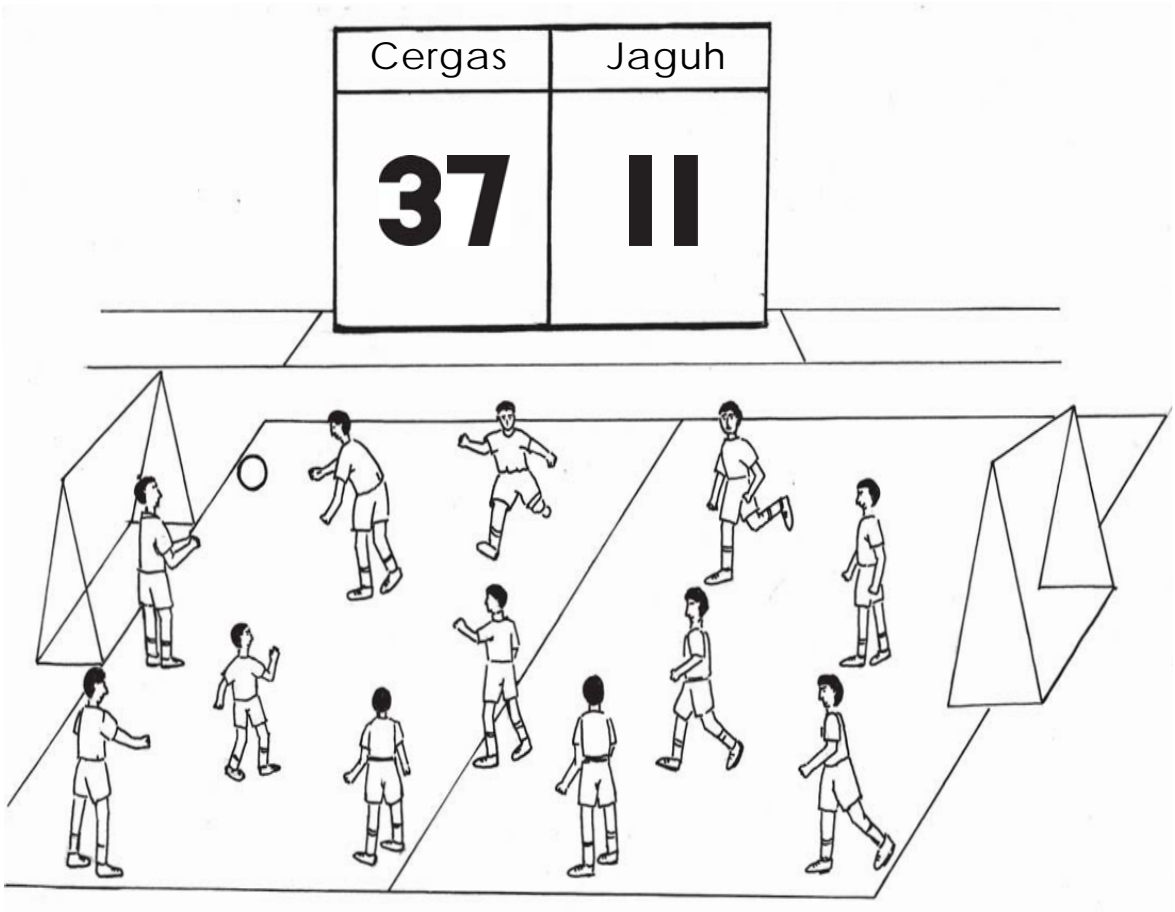

In a handball match, Cergas Team scored 37 goals. Jaguh Team scored 11 goals.

    How many goals scored by both teams?

    Dalam satu perlawanan bola baling, pasukan Cergas menjaringkan 37 *gol. Pasukan Jaguh menjaringkan* 11 *gol.*

    Berapa jumlah jaringan kedua-dua pasukan?

LINUS © *Hak Cipta Kerajaan Malaysia 2013*

19. Zeta had RM45. She used RM14 to buy a present for her sister.

    What is the balance?

    Zeta ada RM45. *Dia membeli hadiah untuk adiknya yang berharga* RM14.

    Berapa baki wang Zeta?

20.

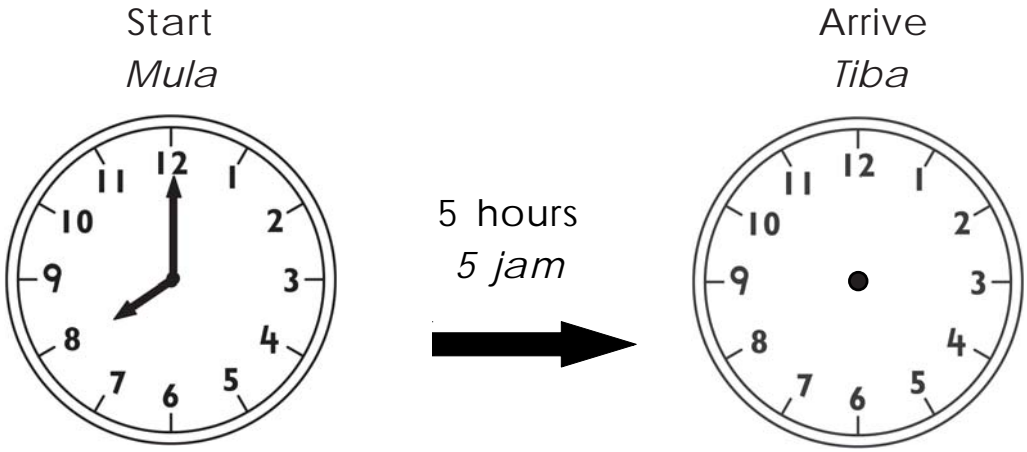

Ramu went back to his hometown at 8 o'clock in the morning. The journey took 5 hours.

    At what time did he arrive?

    Ramu pulang ke kampung pada pukul 8 *pagi. Perjalanan mengambil masa* 5 *jam.*

    Pada pukul berapa Ramu tiba?

pukul ☐ o'clock

LINUS © *Hak Cipta Kerajaan Malaysia 2013*

BORANG PRESTASI INDIVIDU - SARINGAN 1 TAHUN 2 (2013)

NAMA MURID.....KELAS.....

KONSTRUK	ITEM	JAWAPAN		PENCAPAIAN
		BETUL	SALAH	Tandakan (✓) jika menguasai (Semua item mesti betul)
Konstruk 1	1			
	2			
Konstruk 2	3			
	4			
Konstruk 3	5			
	6			
Konstruk 4				
Konstruk 5				
Konstruk 6	7			
	8			
Konstruk 7	9			
	10			
Konstruk 8	11			
	12			
Konstruk 9	13			
	14			
Konstruk 10	15			
	16			
Konstruk 11	17			
	18			
Konstruk 12	19			
	20			

NAMA GURU.....Tanda Tangan Guru.....

LINUS © *Hak Cipta Kerajaan Malaysia 2013*