KEMENTERIAN PELAJARAN MALAYSIA

NKRA - PENDIDIKAN

INSTRUMEN NUMERASI BERTULIS
SARINGAN 1 (SK)
TAHUN 1
2013

MAKLUMAT MURID

NAMA : .....

KELAS : .....

JANTINA : LELAKI ( ) PEREMPUAN ( )

April

1. Instrumen ini adalah dalam dwibahasa.
2. Item dalam Bahasa Inggeris mendahului item yang sepadan dalam Bahasa Melayu.
3. Instrumen ini mengandungi 20 item.
4. Guru **perlu** membantu murid memahami tugasan item.

LINUS © *Hak Cipta Kerajaan Malaysia 2013*

1.

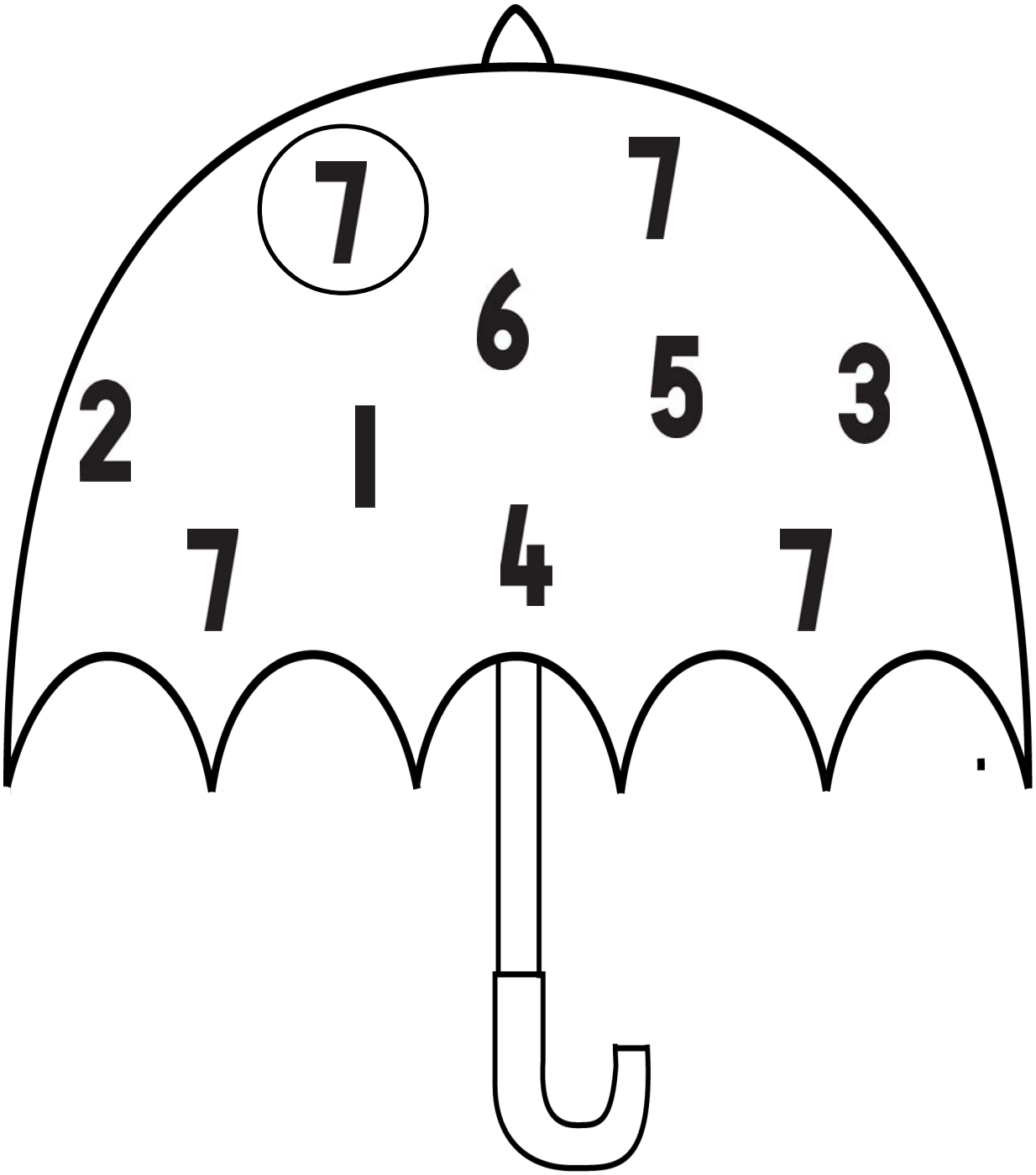

Circle the numerals of 7.
   Bulatkan angka 7.

LINUS © *Hak Cipta Kerajaan Malaysia 2013*

2.

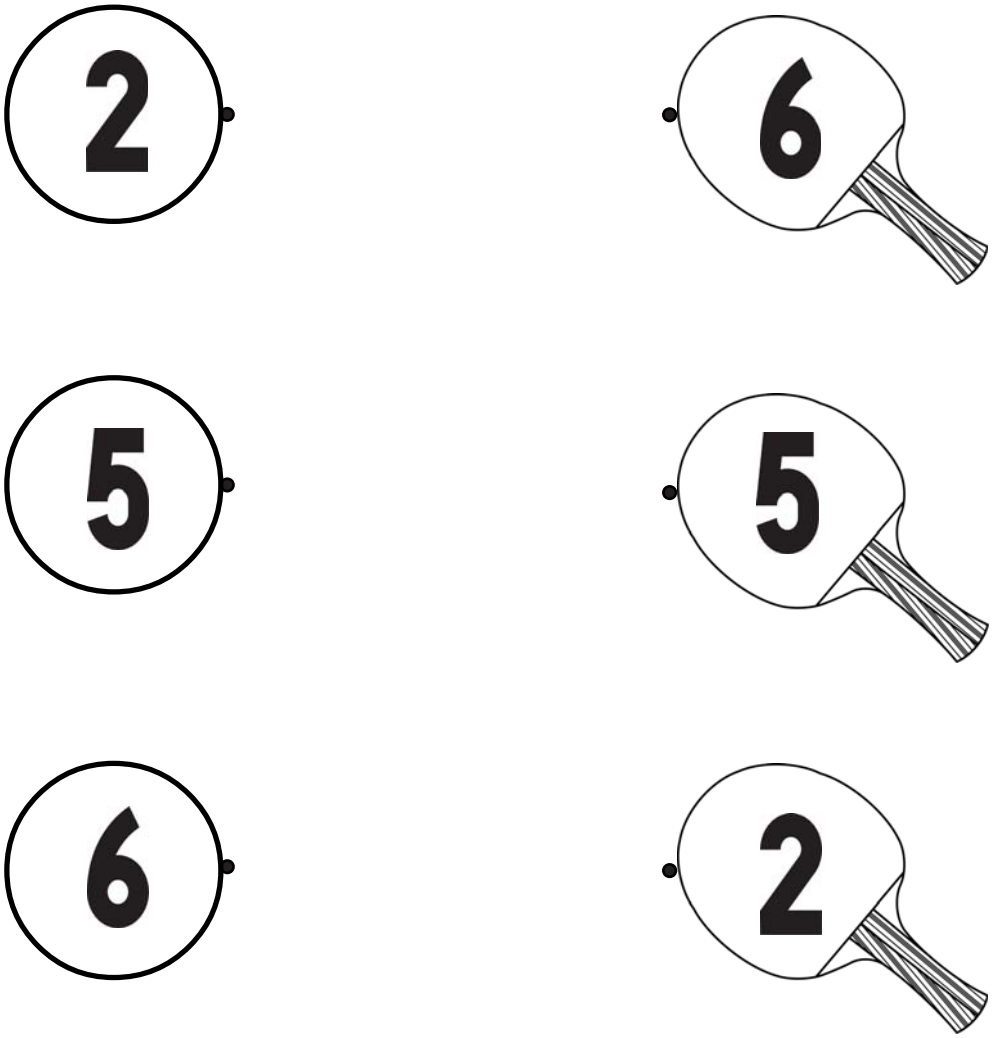

Match the same numerals.
   Padankan angka yang sama.

LINUS © *Hak Cipta Kerajaan Malaysia 2013*

3. Count and circle the correct numerals.
   Bilang dan bulatkan angka yang betul.

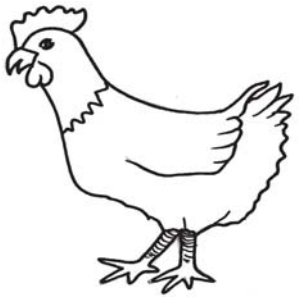	1	2
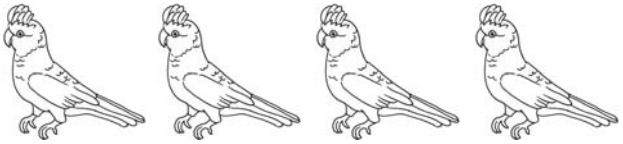	3	4
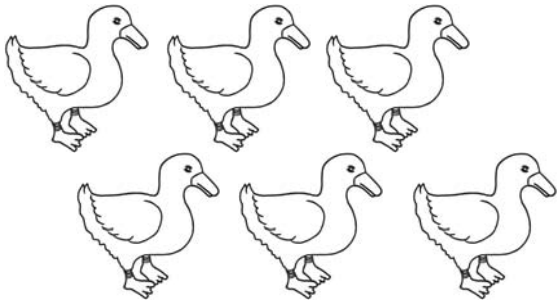	6	7

LINUS © *Hak Cipta Kerajaan Malaysia 2013*

4.

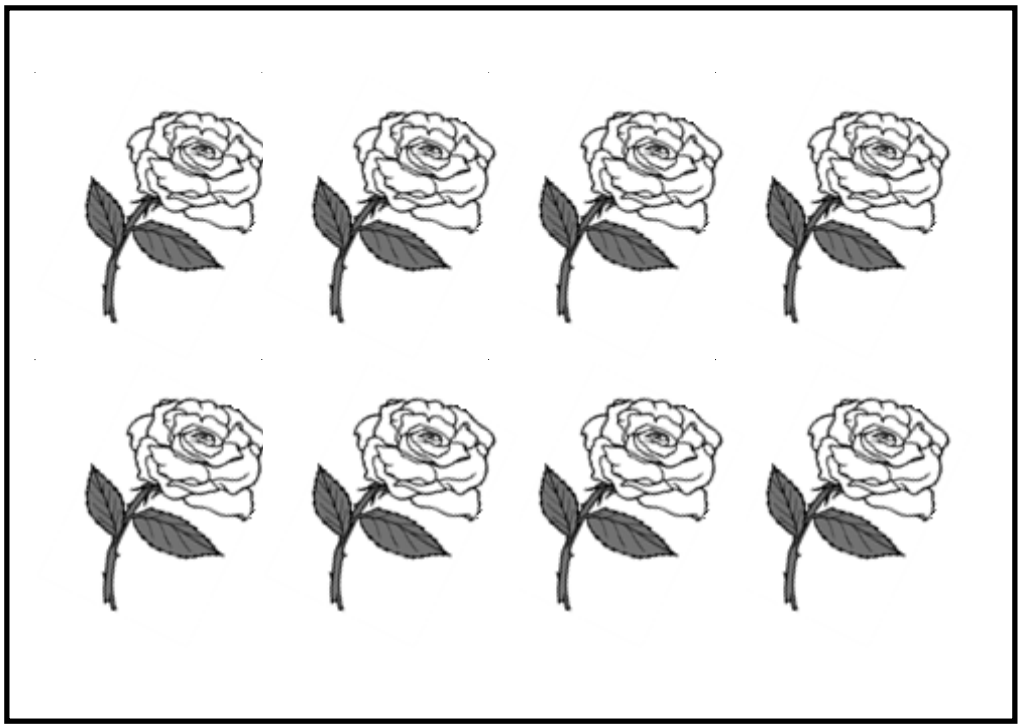

Count the roses and write the correct numeral.
   Bilang bunga mawar dan tulis angka yang betul.

LINUS © *Hak Cipta Kerajaan Malaysia 2013*

5.

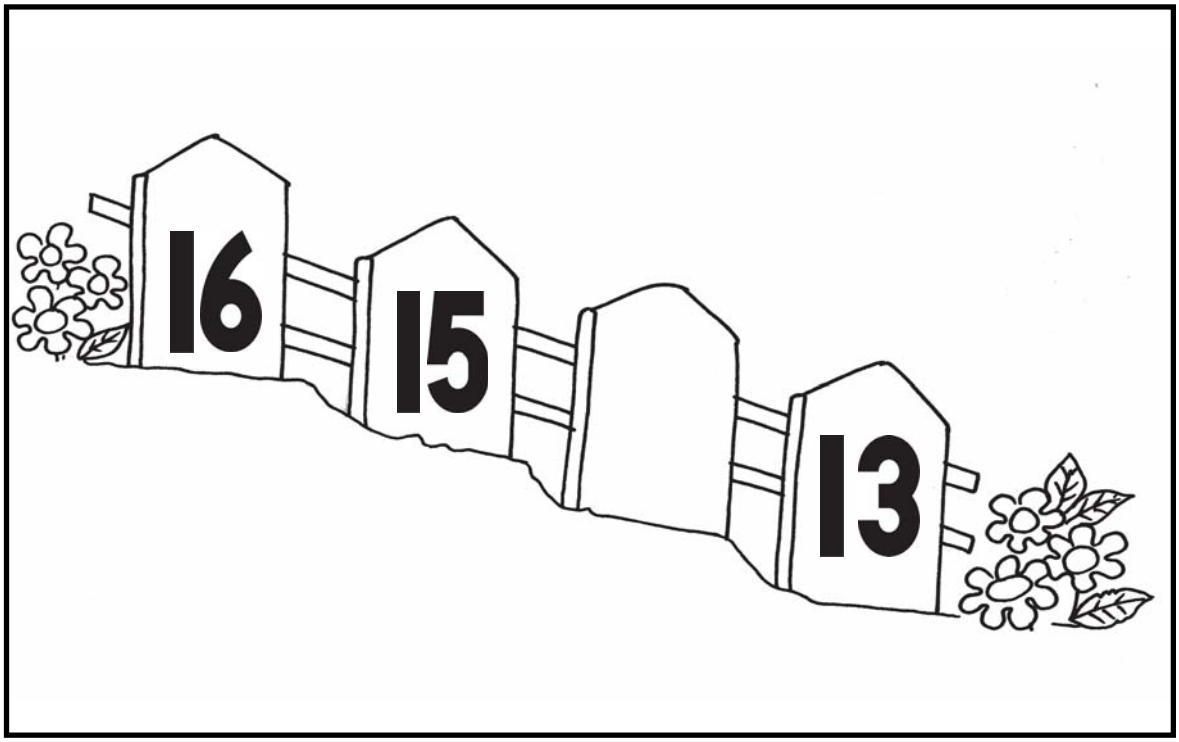

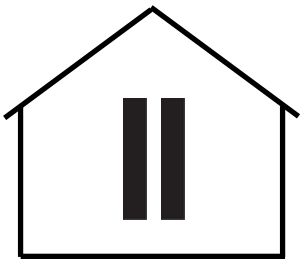

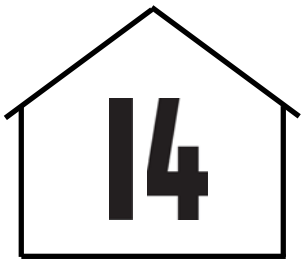

Circle the missing number.
   Bulatkan nombor yang tertinggal.

LINUS © *Hak Cipta Kerajaan Malaysia 2013*

6.

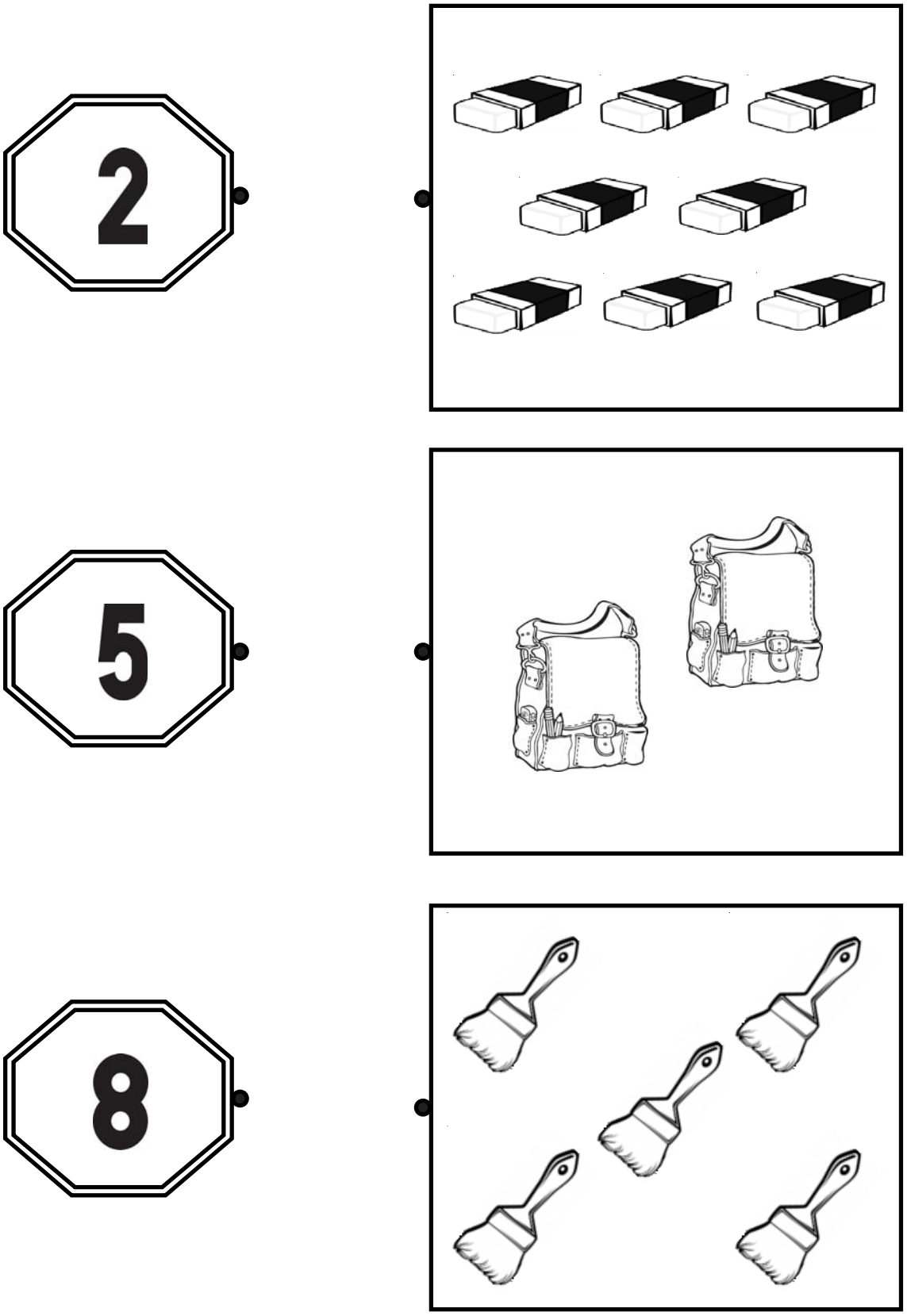

Match the number with the correct number of objects.
   Padankan nombor dengan bilangan objek yang betul.

LINUS © *Hak Cipta Kerajaan Malaysia 2013*

7.

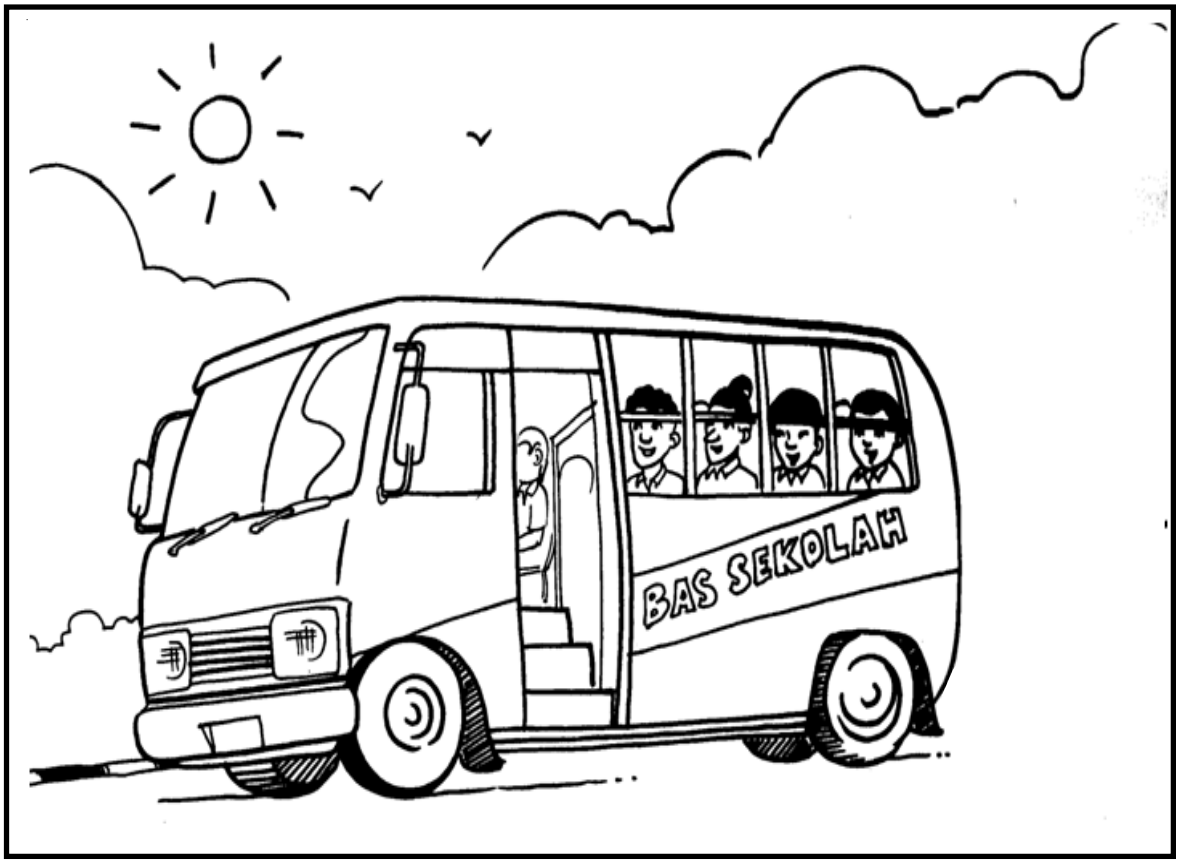

Tick (✓) the correct time.
   Tandakan (✓) pada waktu yang betul.

day *siang*	night *malam*
☐	☐

LINUS © *Hak Cipta Kerajaan Malaysia 2013*

8.

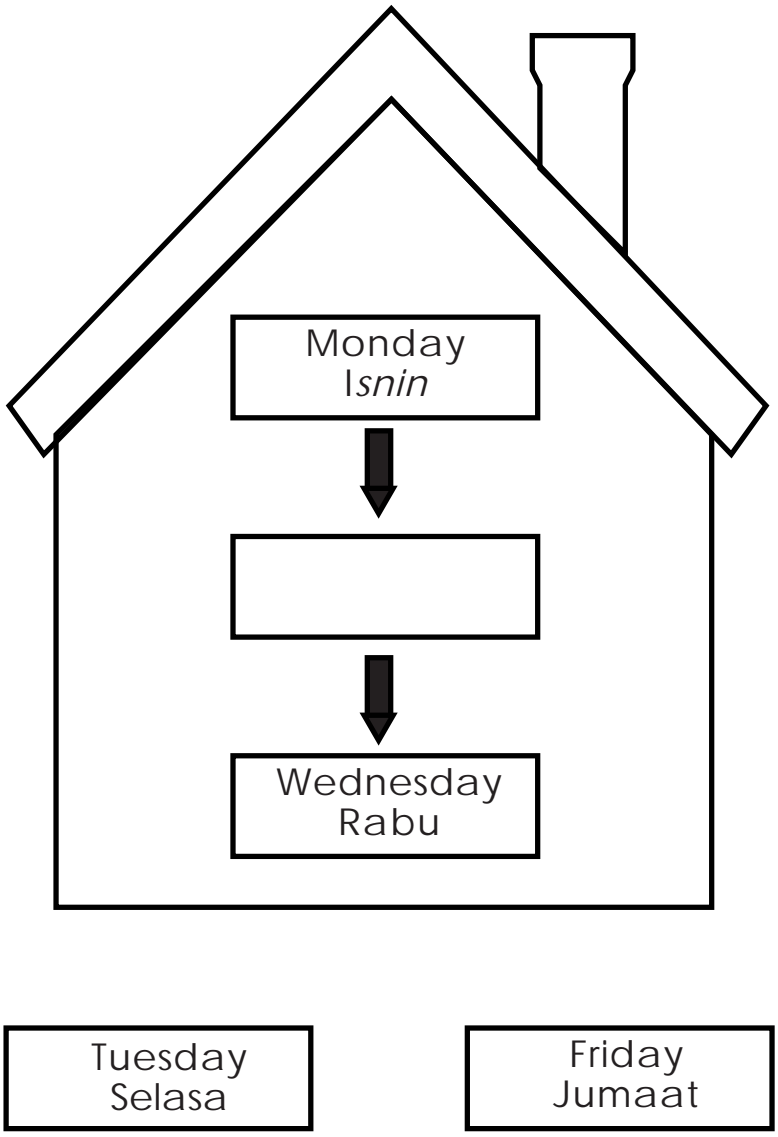

Circle the correct day.
   Bulatkan nama hari yang betul.

LINUS © *Hak Cipta Kerajaan Malaysia 2013*

9. Add.

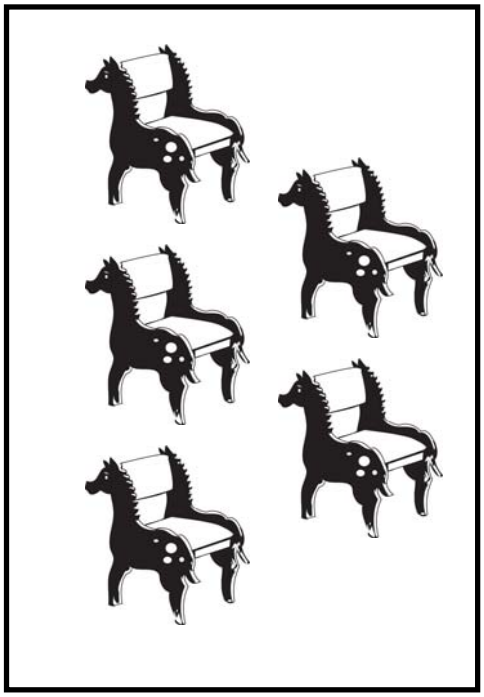

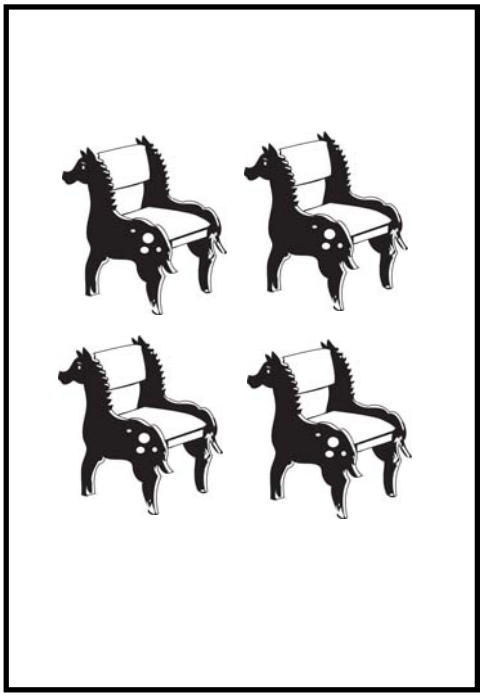

   Tambah.

and
dan

$$5 + 4 = \square$$

LINUS © *Hak Cipta Kerajaan Malaysia 2013*

10.

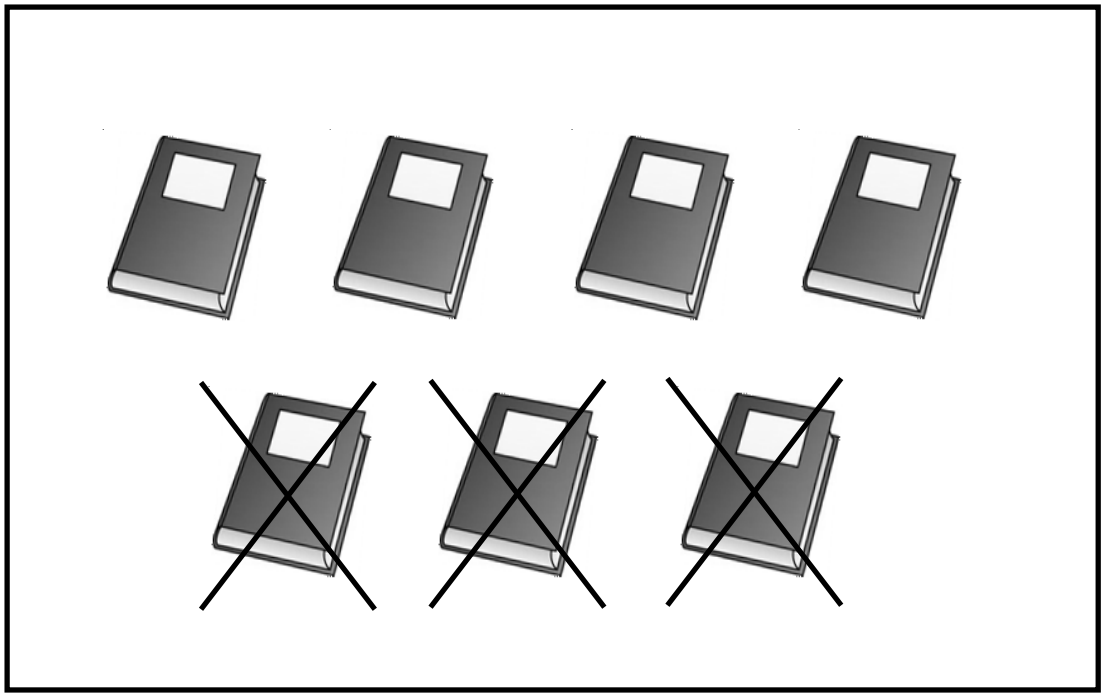

Subtract.
Tolak.

$$7 - 3 = \square$$

LINUS © *Hak Cipta Kerajaan Malaysia 2013*

11.

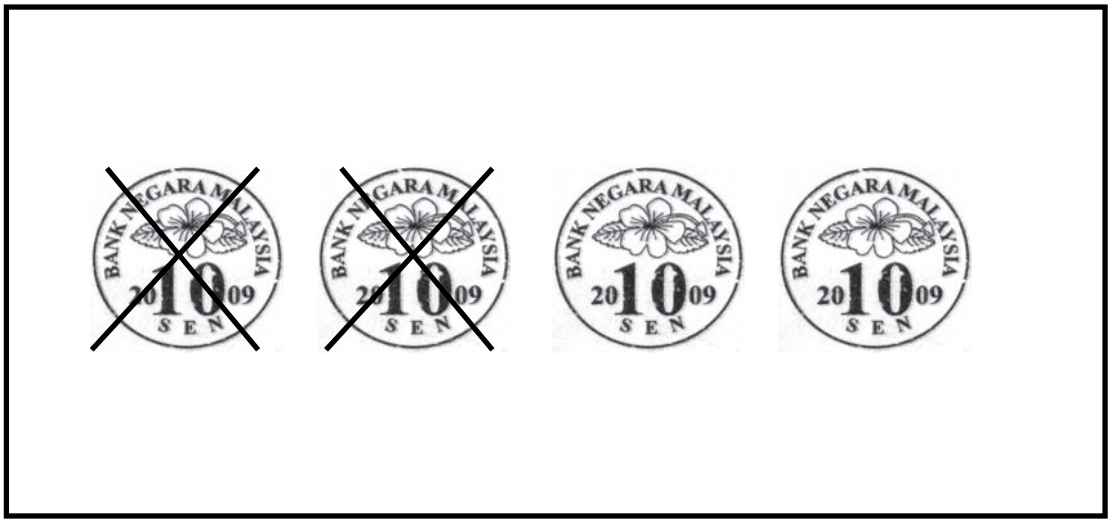

Tick (✓) the correct answer.
Tandakan (✓) pada jawapan yang betul.

40 sen − 20 sen = 20 sen ☐

40 sen − 30 sen = 30 sen ☐

LINUS © *Hak Cipta Kerajaan Malaysia 2013*

12.

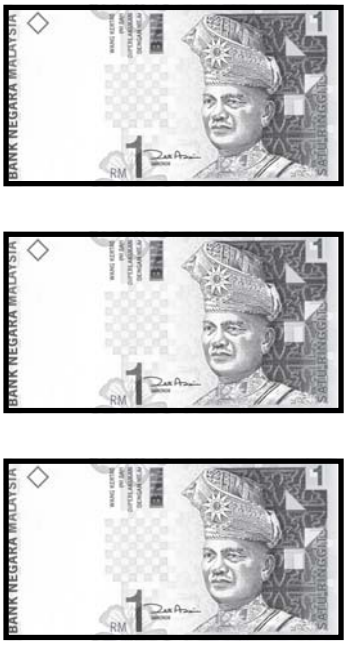

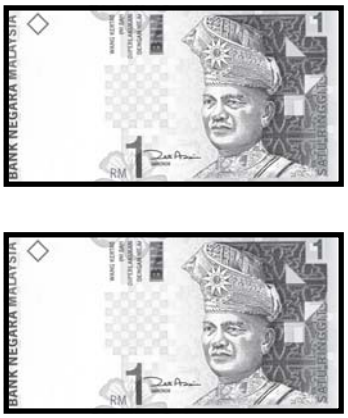

Circle the correct answer.
Bulatkan jawapan yang betul.

and
dan

RM4

RM5

LINUS © *Hak Cipta Kerajaan Malaysia 2013*

13.

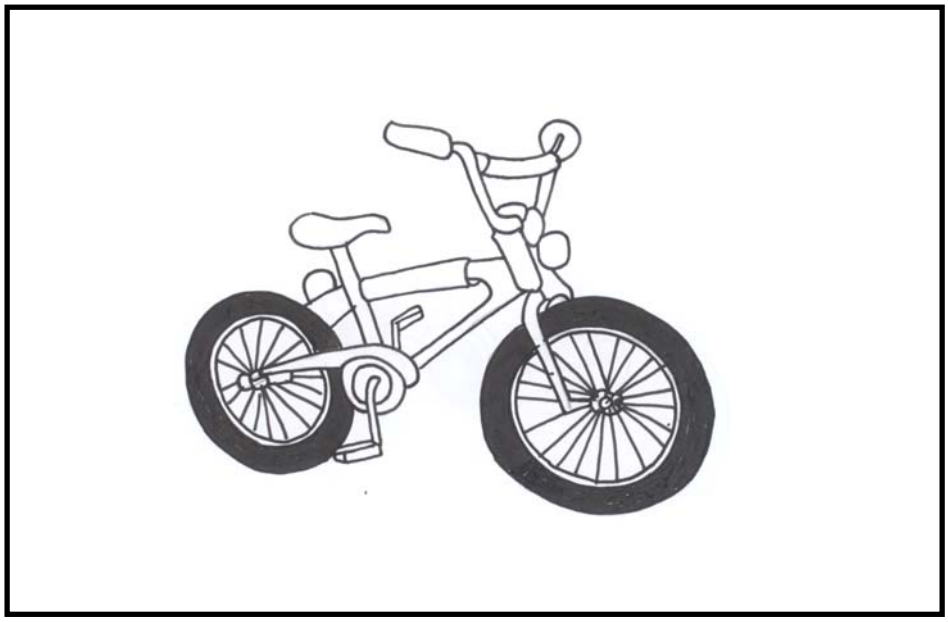

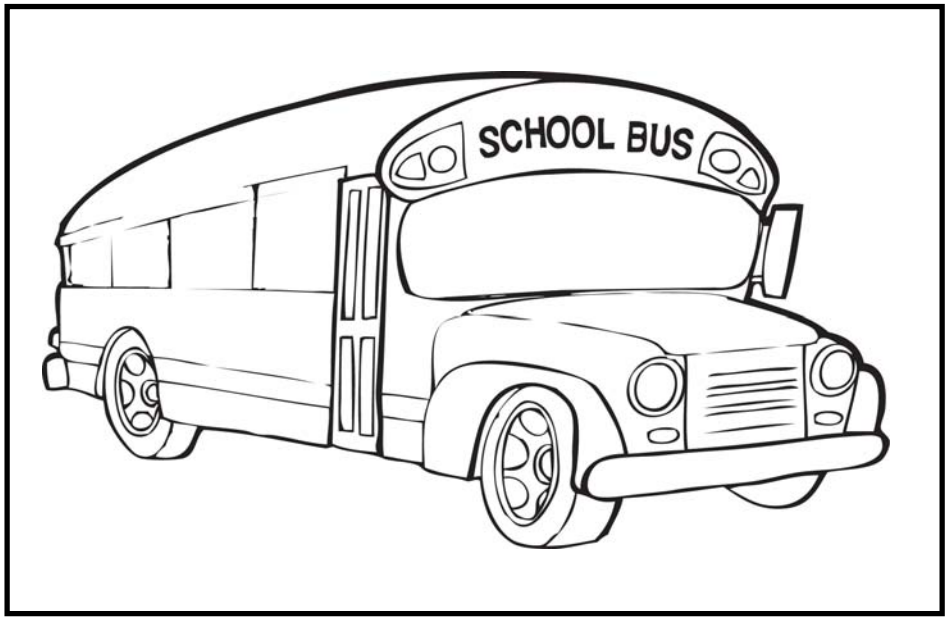

Tick (✓) the heavier object.
Tandakan (✓) pada objek yang lebih berat.

LINUS © *Hak Cipta Kerajaan Malaysia 2013*

14.

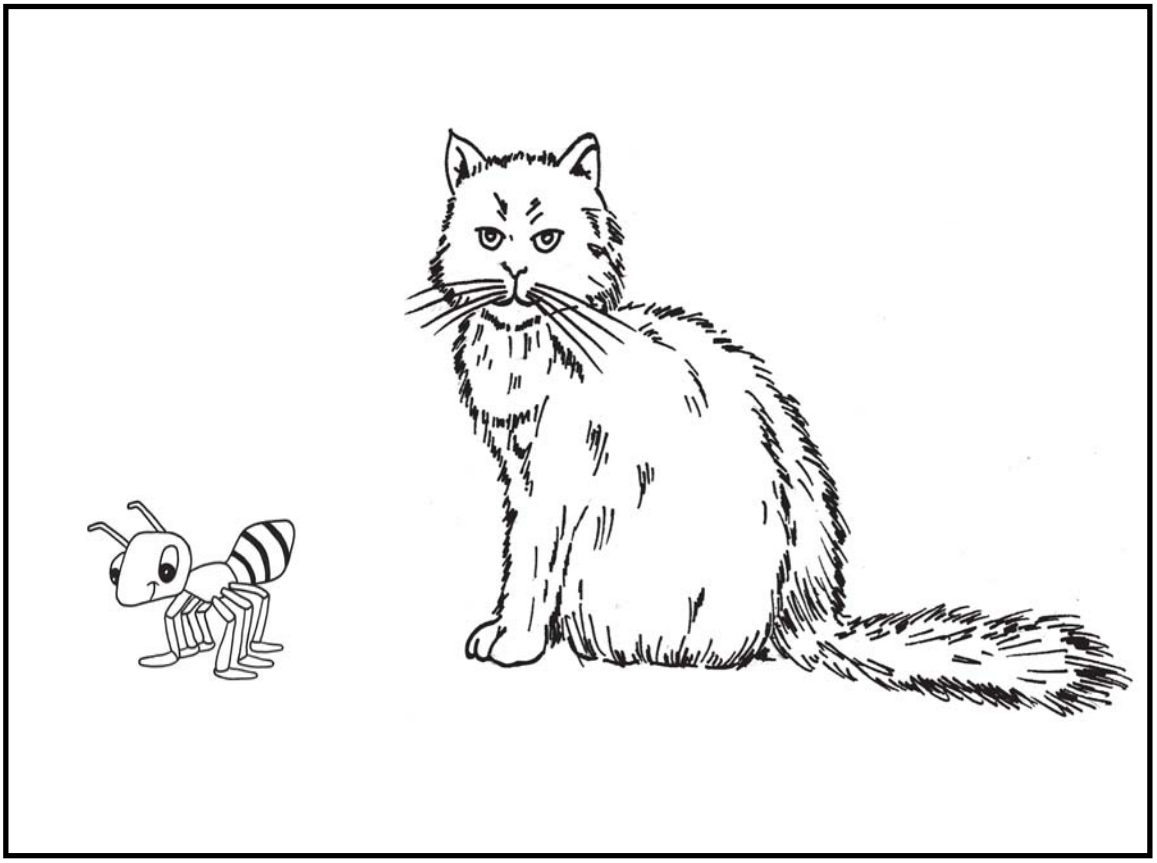

Circle the smaller object.
Bulatkan objek yang lebih kecil.

LINUS © *Hak Cipta Kerajaan Malaysia 2013*

15.

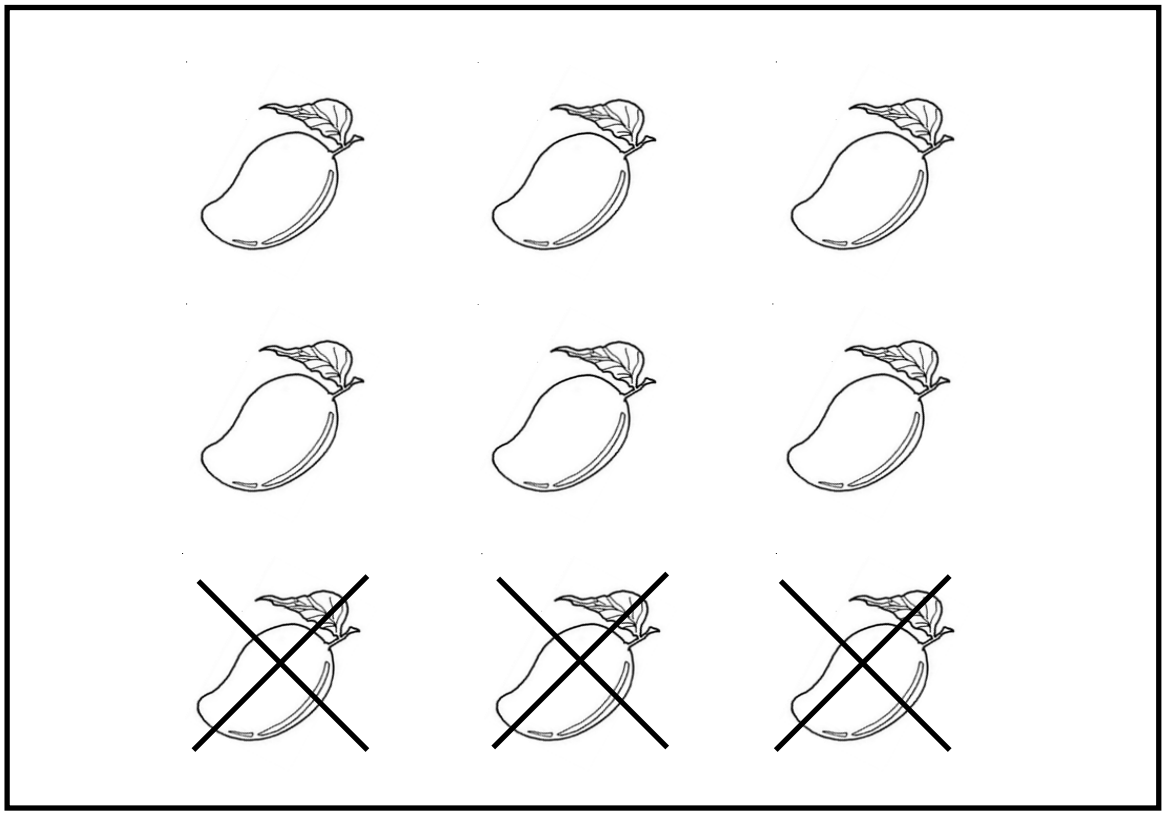

Write the symbol (+) or (–) in the box.
Tulis simbol (+) *atau* (–) *di dalam petak.*

9 ☐ 3 = 6

LINUS © *Hak Cipta Kerajaan Malaysia 2013*

16.

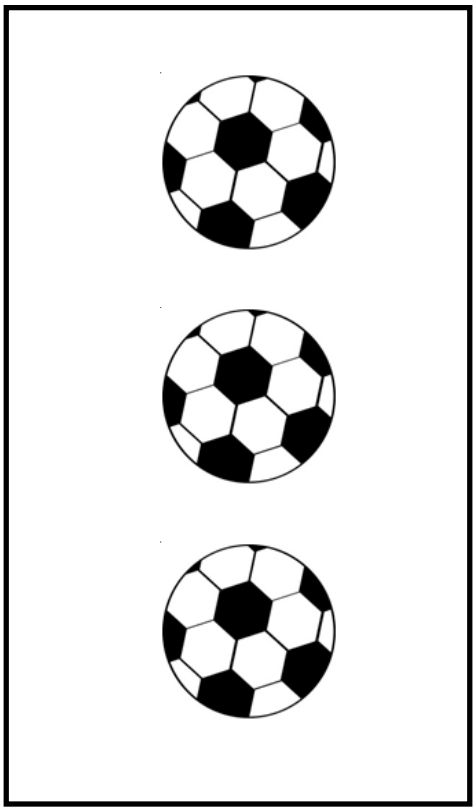

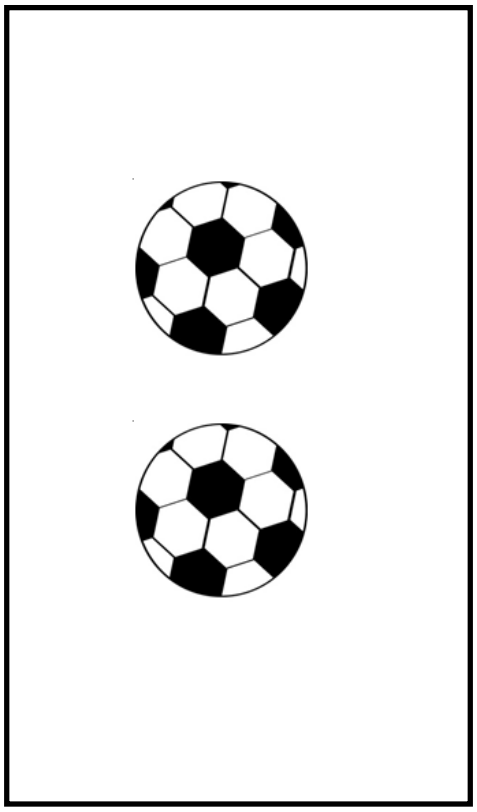

Write the symbol (+) or (–) in the box.
Tulis simbol (+) *atau* (–) *di dalam petak.*

and
dan

3 ☐ 2 = 5

LINUS © *Hak Cipta Kerajaan Malaysia 2013*

17.

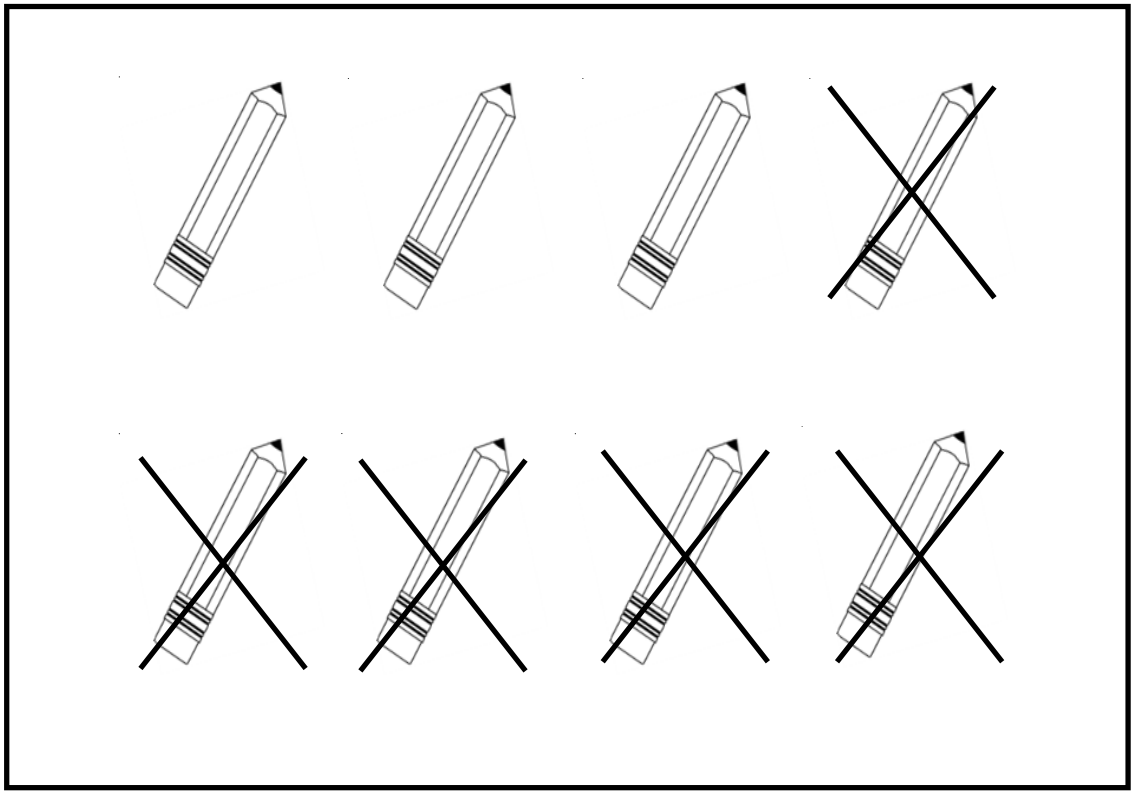

Rosnah bought 8 pencils. She gave 5 pencils to Zura. How many pencils are left?
Rosnah membeli 8 *pensel.* 5 *pensel diberikan kepada Zura. Berapa pensel yang tinggal*?

LINUS © *Hak Cipta Kerajaan Malaysia 2013*

18.

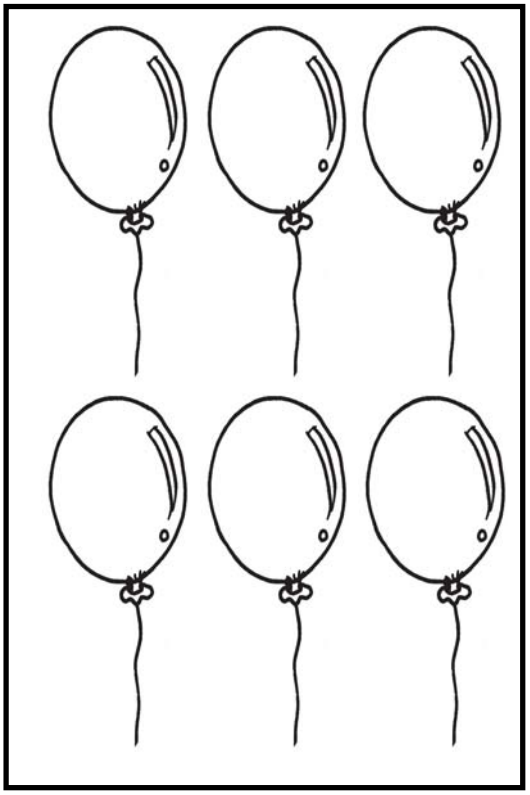

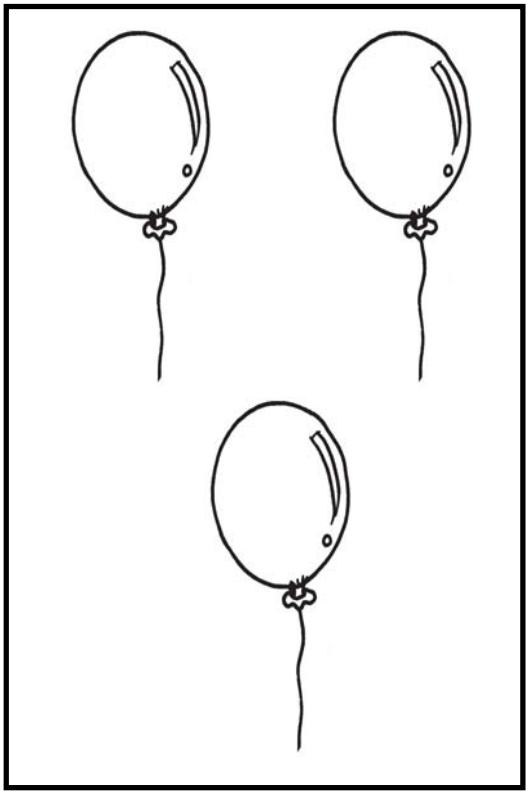

Albert has 6 balloons. Ranjit has 3 balloons.
How many balloons altogether?
Albert ada 6 *belon. Ranjit ada* 3 *belon.*
Berapa belon semuanya?

and
dan

LINUS © *Hak Cipta Kerajaan Malaysia 2013*

19.

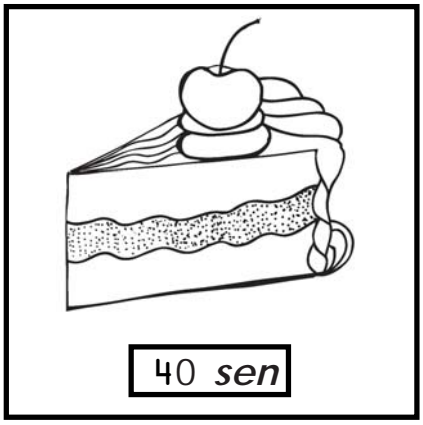

Suzy had 50 sen. She bought a piece of cake that priced 40 sen.

    What is the balance?

    Suzy ada 50 *sen. Dia membeli sepotong kek berharga* 40 *sen.*

    Berapa baki wang?

sen

LINUS © *Hak Cipta Kerajaan Malaysia 2013*

20.

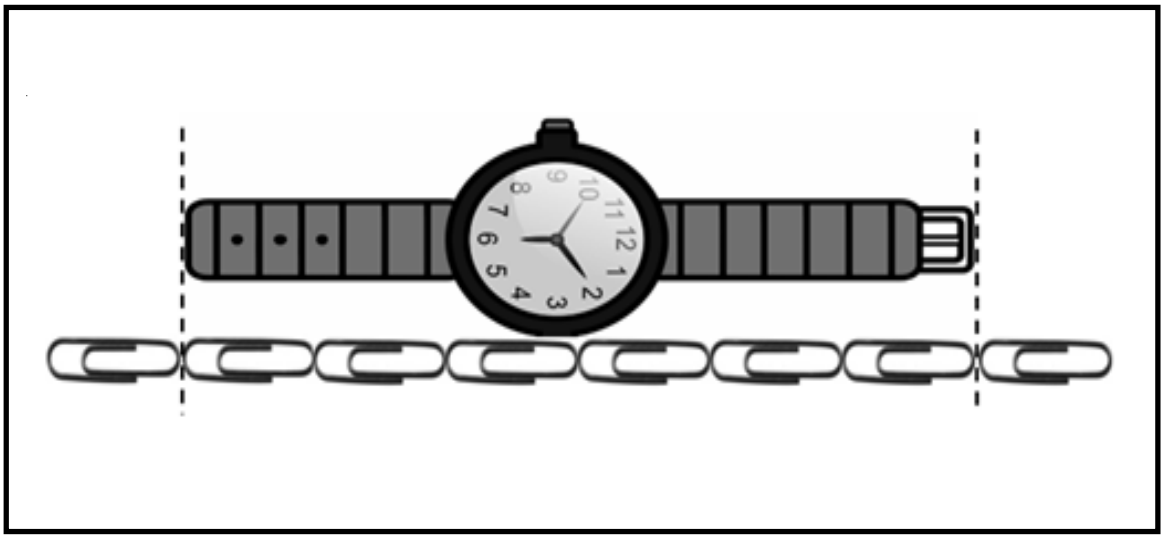

How many paper clips equal to the length of the watch?
Berapakah jumlah klip kertas yang sama panjang dengan jam tangan itu?

LINUS © *Hak Cipta Kerajaan Malaysia 2013*

BORANG PRESTASI INDIVIDU - SARINGAN 1 TAHUN 1 (2013)

NAMA MURID.....KELAS.....

KONSTRUK	ITEM	JAWAPAN		PENCAPAIAN
		BETUL	SALAH	Tandakan (✓) jika menguasai (Semua item mesti betul)
Konstruk 1	1			
	2			
Konstruk 2	3			
	4			
Konstruk 3	5			
	6			
Konstruk 4				
Konstruk 5				
Konstruk 6	7			
	8			
Konstruk 7	9			
	10			
Konstruk 8	11			
	12			
Konstruk 9	13			
	14			
Konstruk 10	15			
	16			
Konstruk 11	17			
	18			
Konstruk 12	19			
	20			

NAMA GURU.....Tanda Tangan Guru.....

LINUS © *Hak Cipta Kerajaan Malaysia 2013*